Mitosis Identification

Identify the stage of the Cell Cycle

1	2	3	4	5
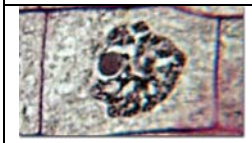	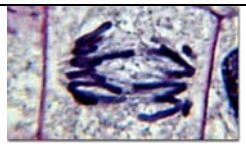	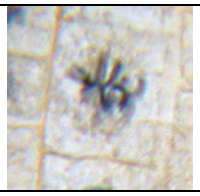	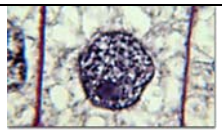	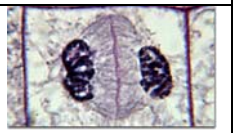

6	7	8	9	10
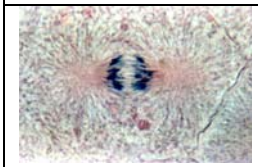	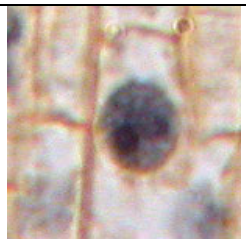	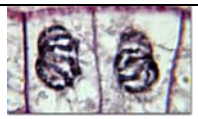	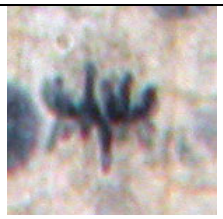	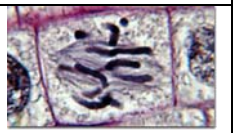

11	12	13	14	15
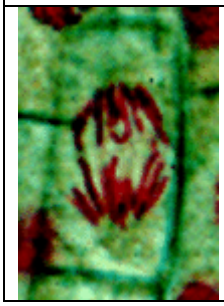	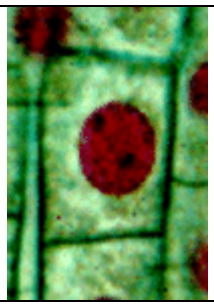	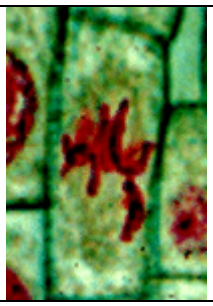	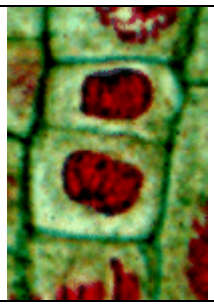	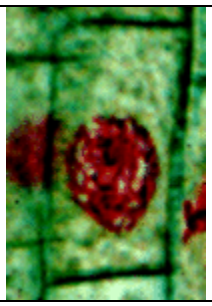

16	17	18	19	20
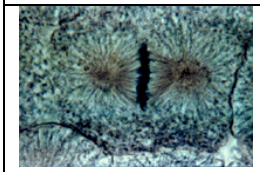	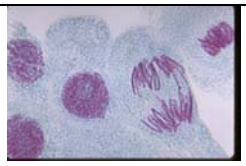	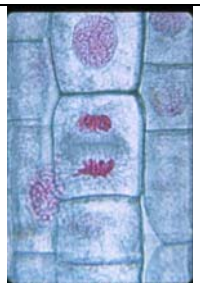	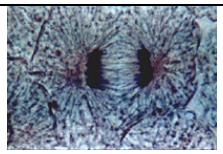	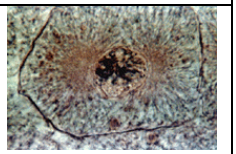

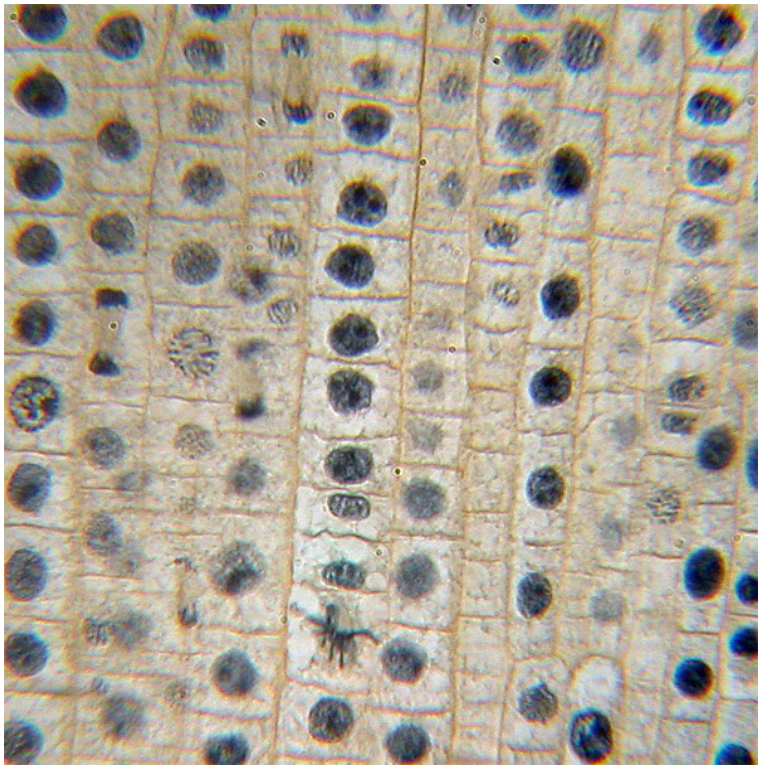

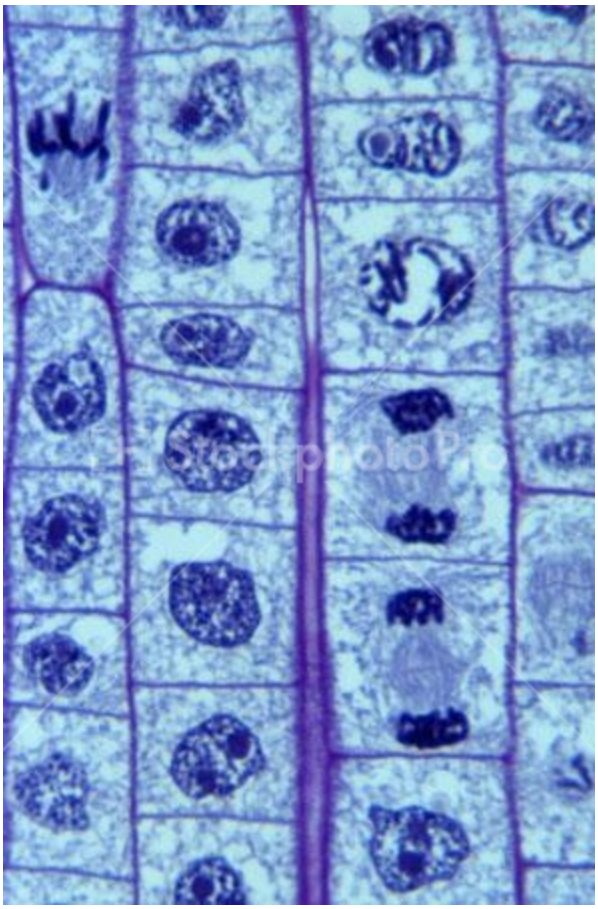

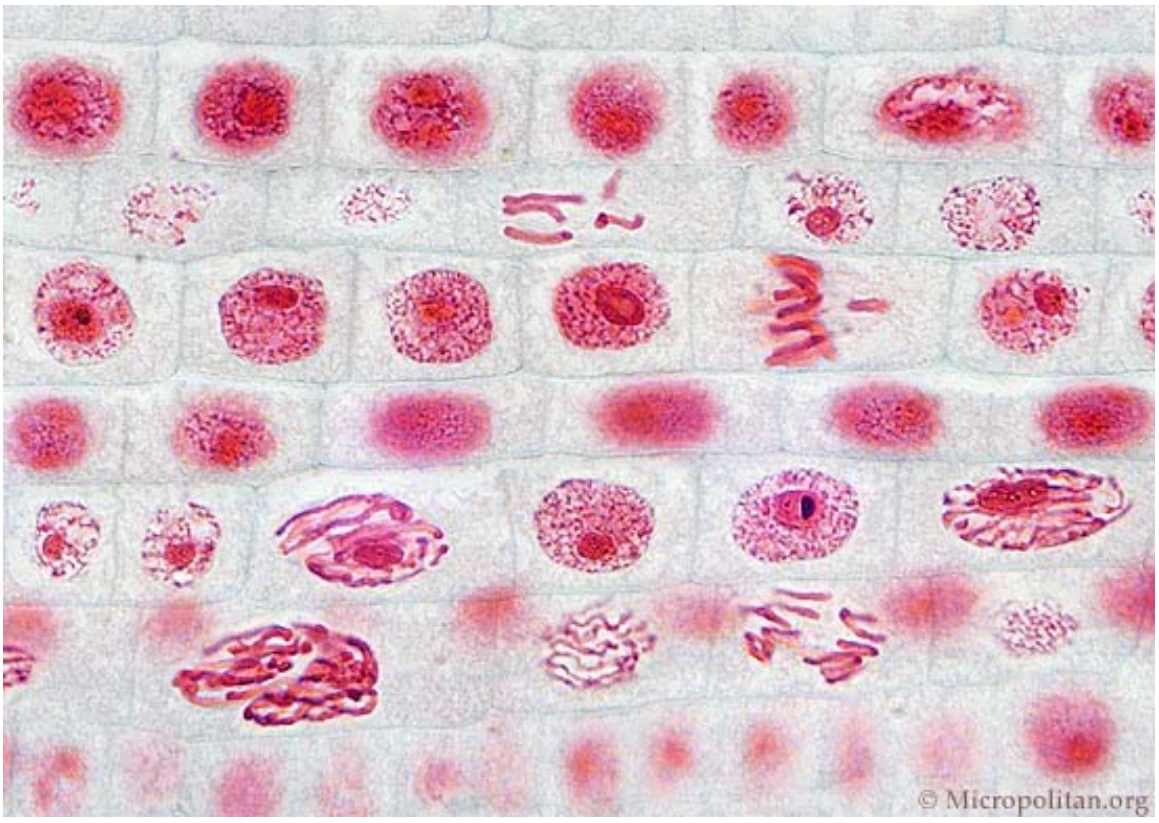

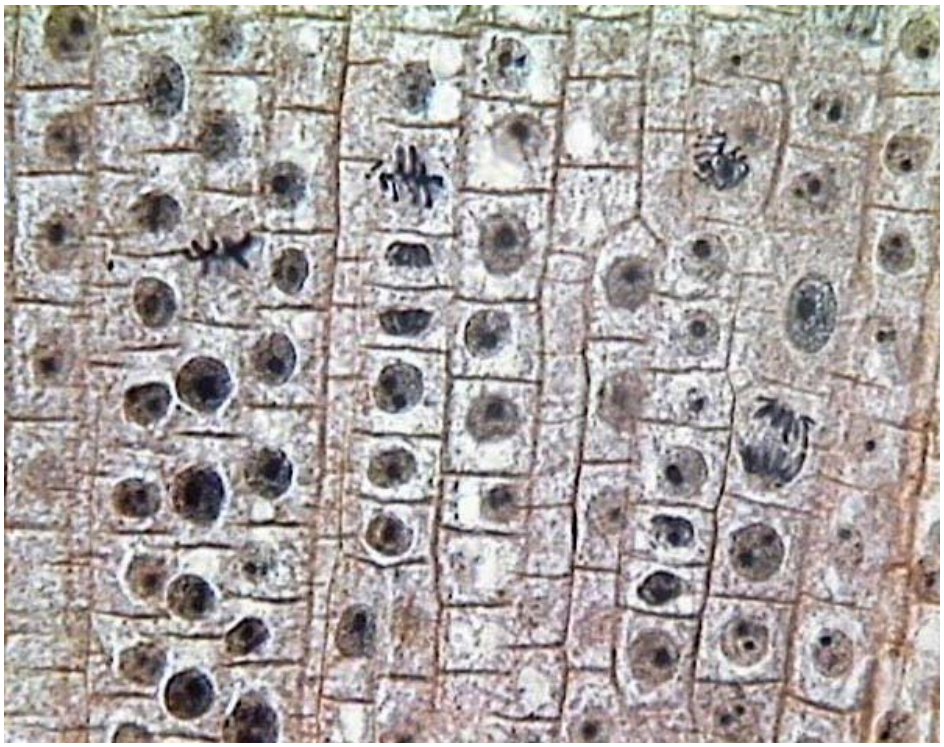

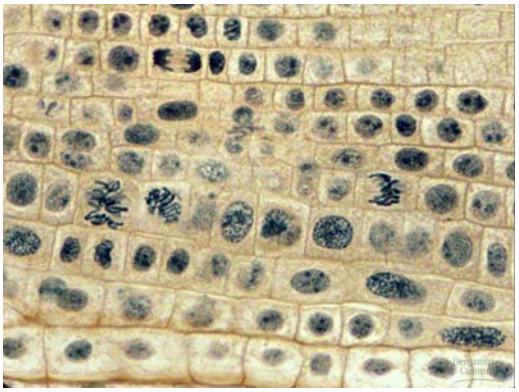

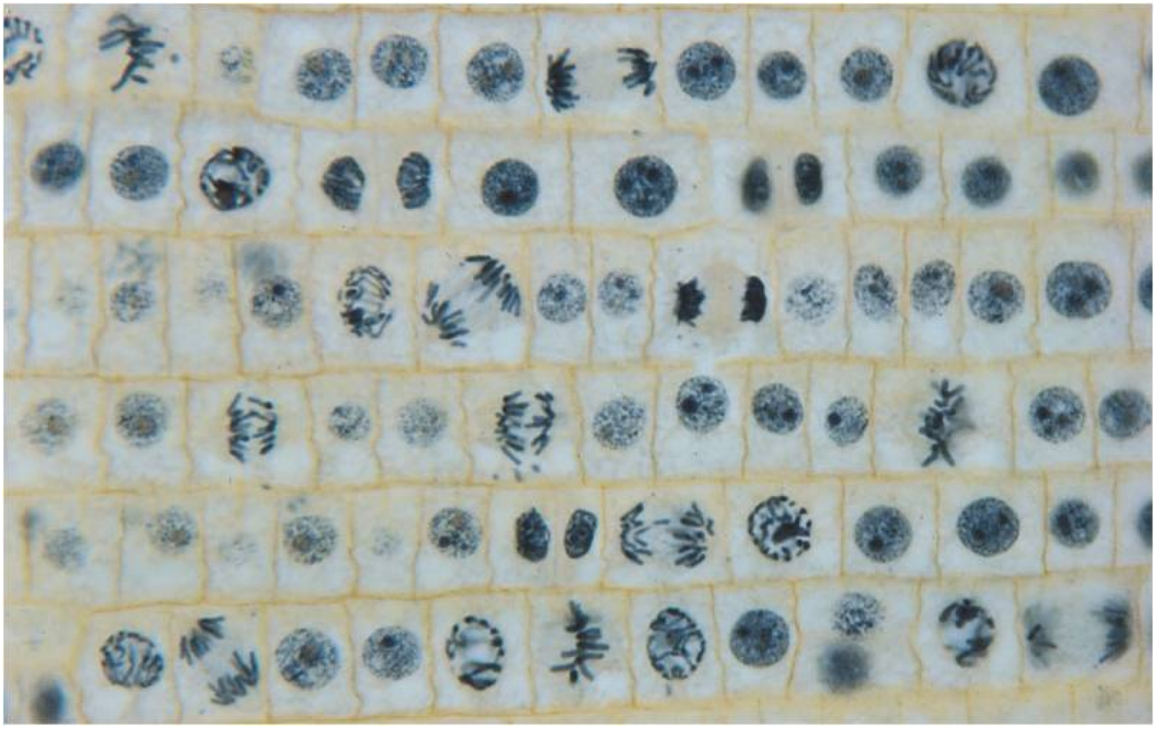

Find each stage of the Cell Cycle in each picture. Label with the marker and check with Mr. Whitaker.