Can you identify the following?

You will be shown a series of photos. Tell if each photo represents an item composed of an element, compound, or mixture.

Review:

- An **element** contains just one type of atom.
- A **compound** contains two or more different atoms joined together.
- A **mixture** contains two or more different substances that are only physically joined together, not chemically.
  - A mixture can contain both elements and compounds.

Element, Compound, or Mixture?

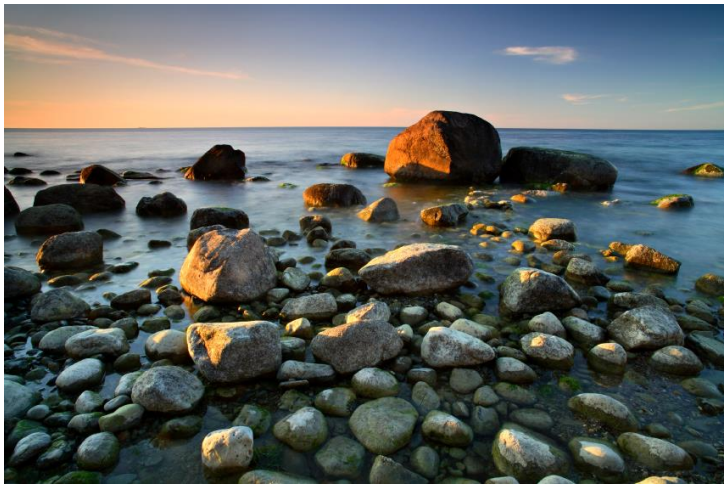

Rocks

Element, Compound, or Mixture?

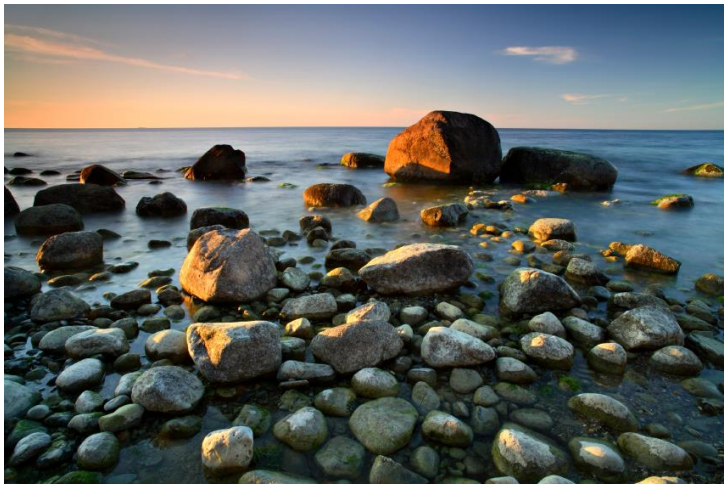

Rocks

Element, Compound, or Mixture?

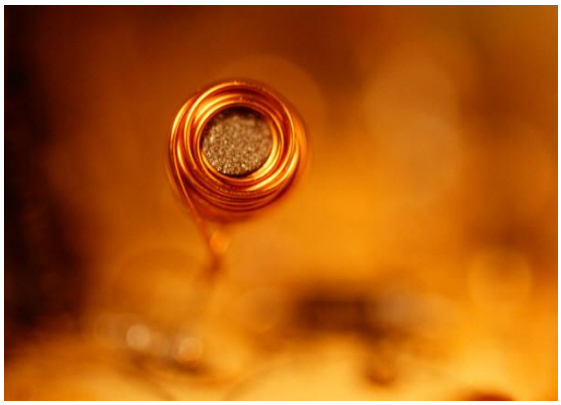

Copper

Element, Compound, or Mixture?

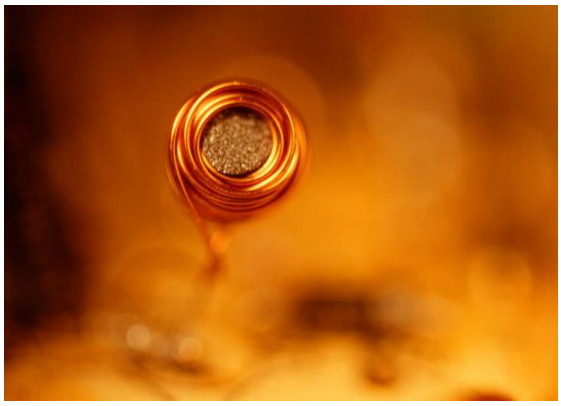

Copper

Cu

Element, Compound, or Mixture?

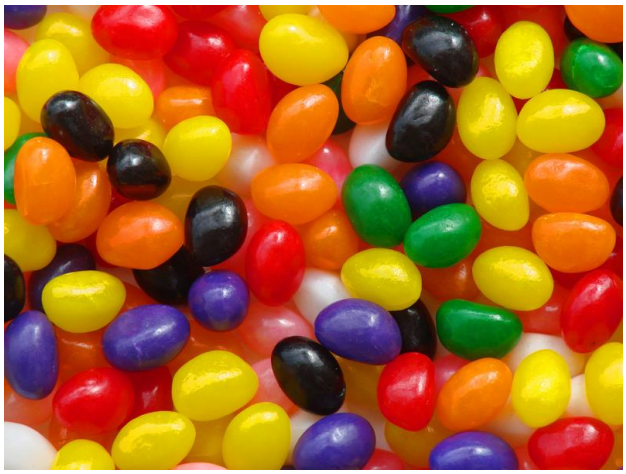

Jelly Beans

Element, Compound, or Mixture?

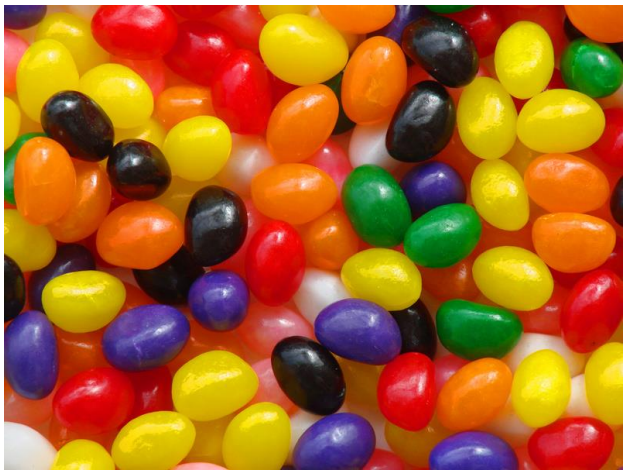

Jelly Beans

Element, Compound, or Mixture?

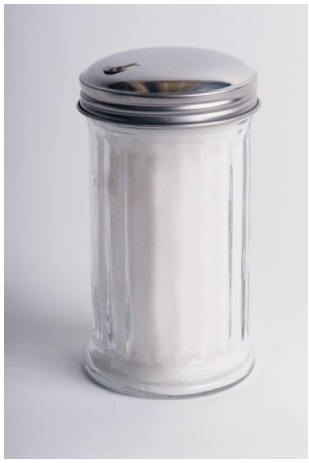

Table Sugar

Element, Compound, or Mixture?

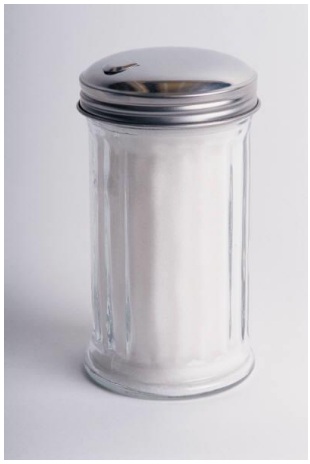

Table Sugar

$C_{12}H_{22}O_{11}$

Element, Compound, or Mixture?

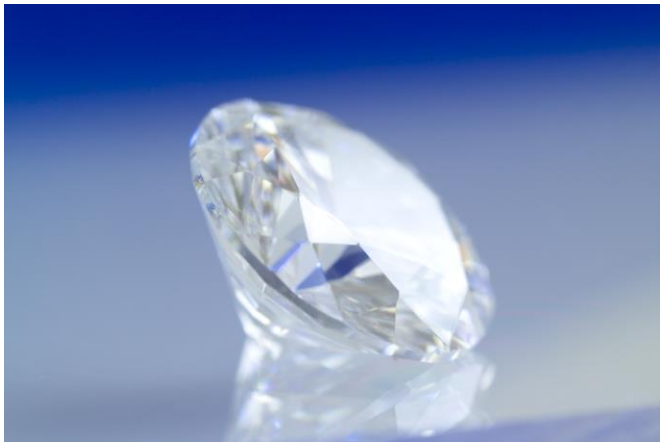

Diamond

Element, Compound, or Mixture?

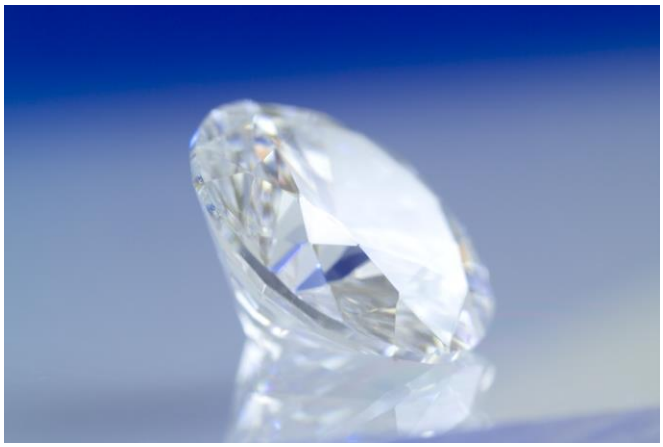

Diamond

C

Element, Compound, or Mixture?

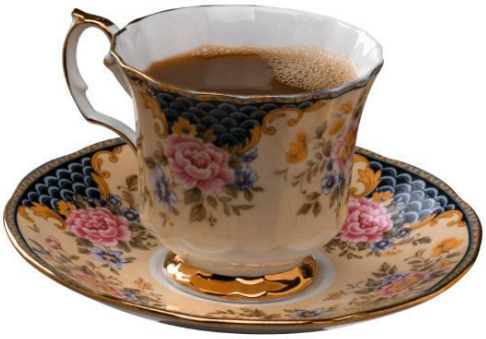

Tea

Element, Compound, or Mixture?

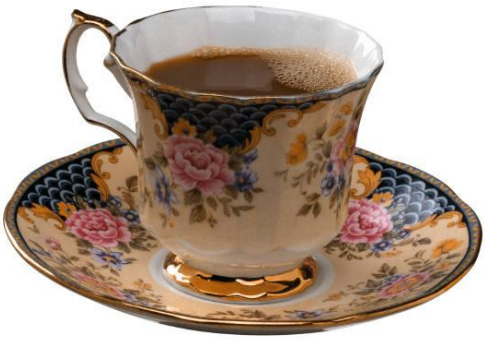

Tea

Element, Compound, or Mixture?

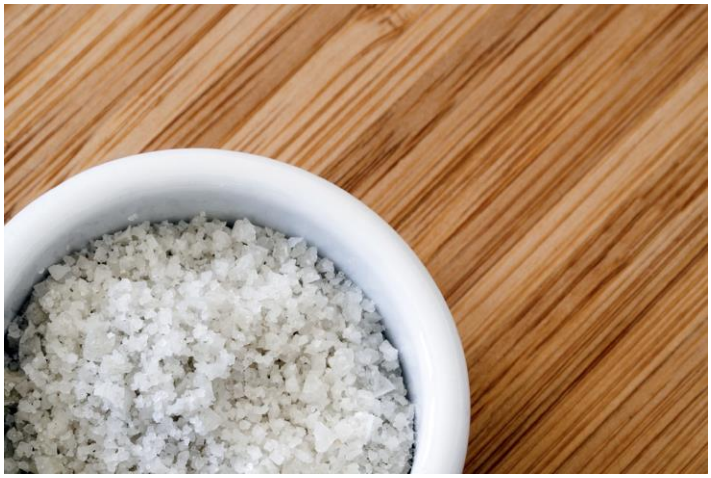

Salt

Element, Compound, or Mixture?

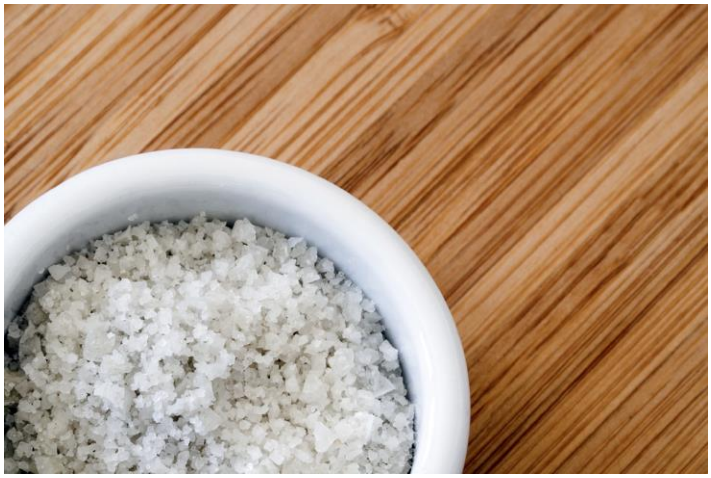

NaCl

Salt

Element, Compound, or Mixture?

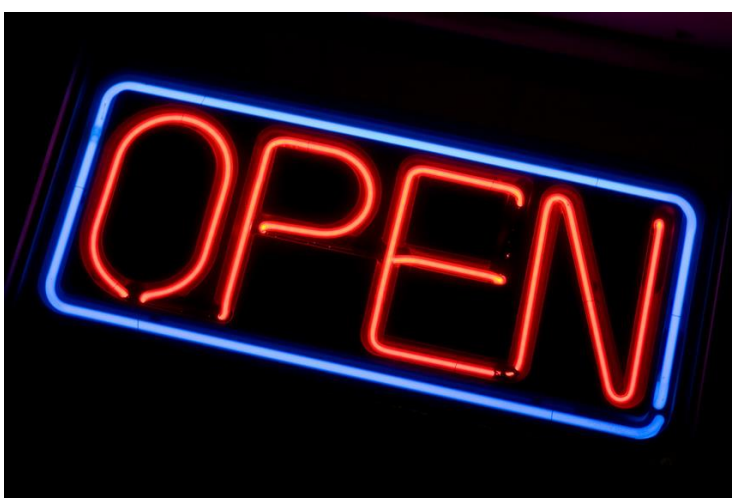

Neon Gas

Element, Compound, or Mixture?

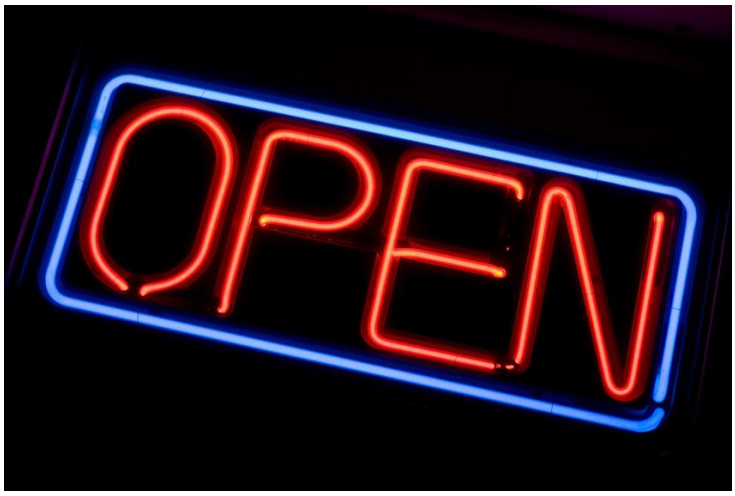

Ne

Neon Gas

Element, Compound, or Mixture?

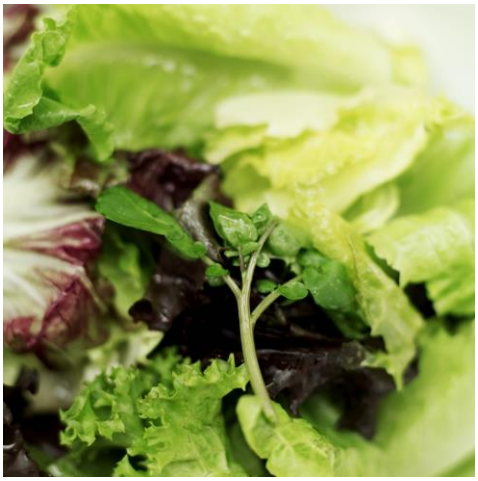

Salad

Element, Compound, or Mixture?

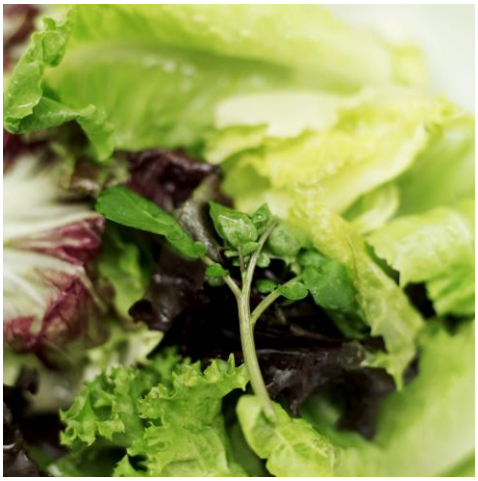

Salad

Element, Compound, or Mixture?

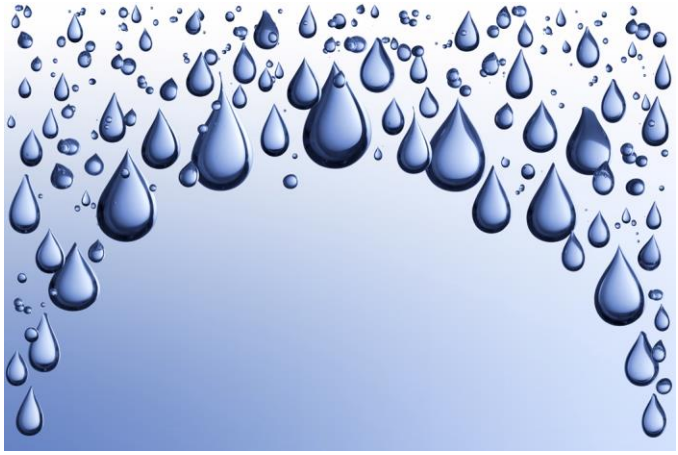

Pure Water

Element, Compound, or Mixture?

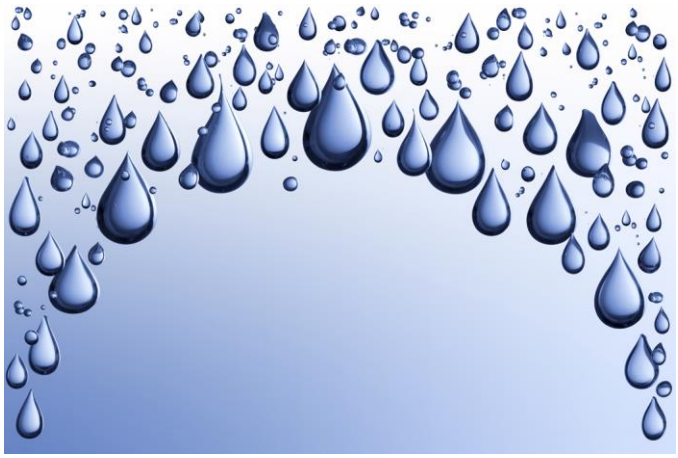

Pure Water

H_2O

Element, Compound, or Mixture?

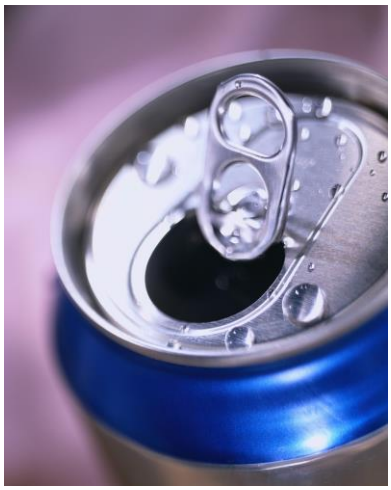

Aluminum

Element, Compound, or Mixture?

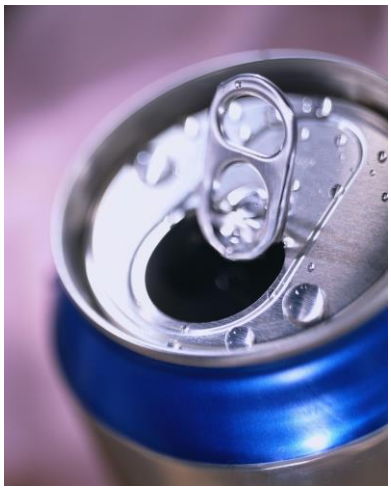

Aluminum

Al

Element, Compound, or Mixture?

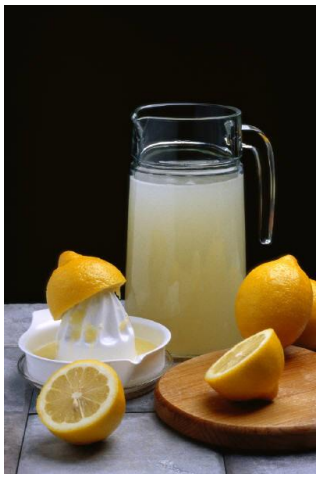

Lemonade

Element, Compound, or Mixture?

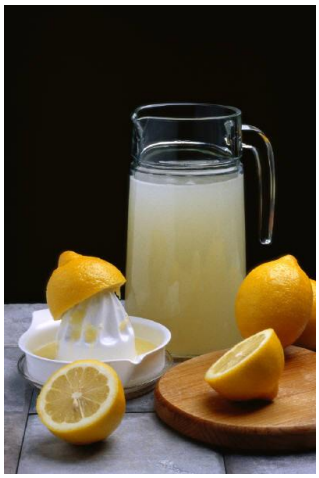

Lemonade

Element, Compound, or Mixture?

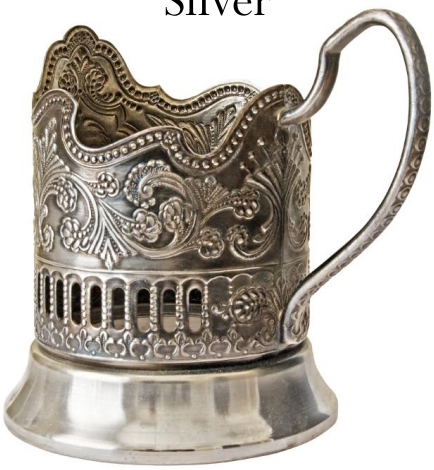

Silver

Element, Compound, or Mixture?

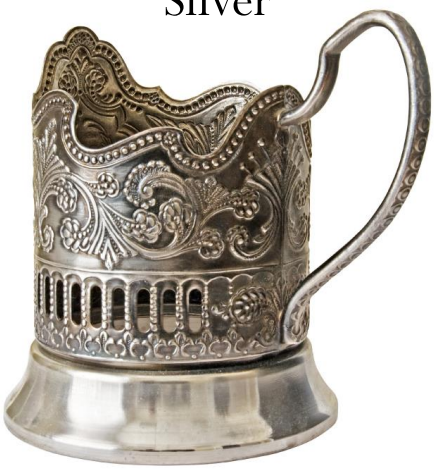

Silver

Ag

Element, Compound, or Mixture?

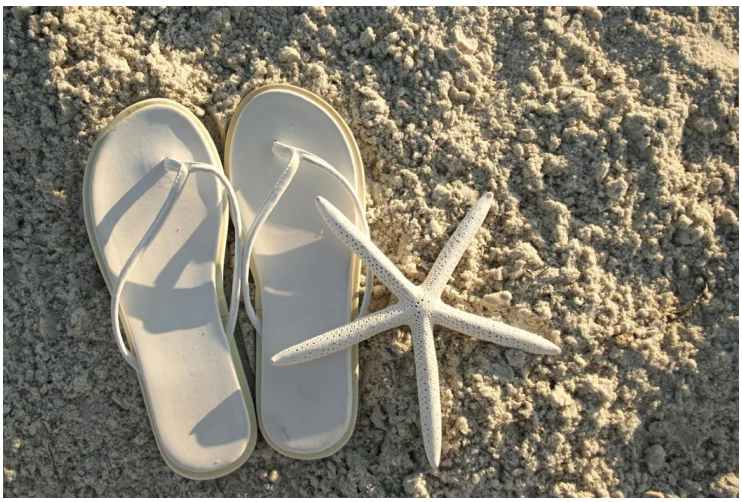

Sand

Element, Compound, or Mixture?

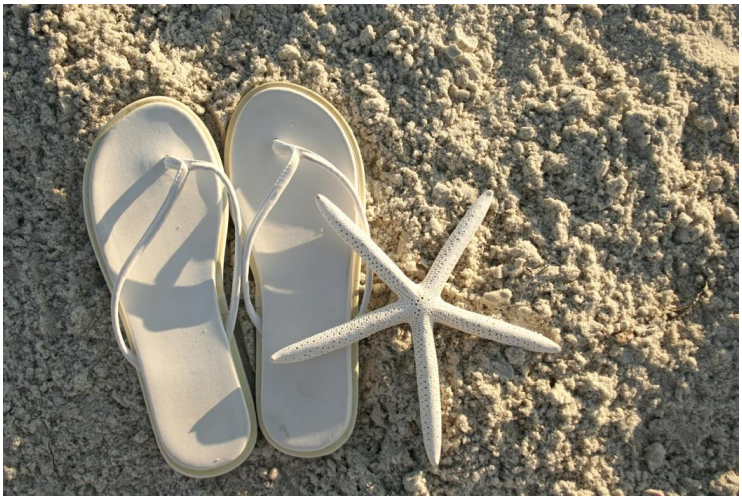

Sand